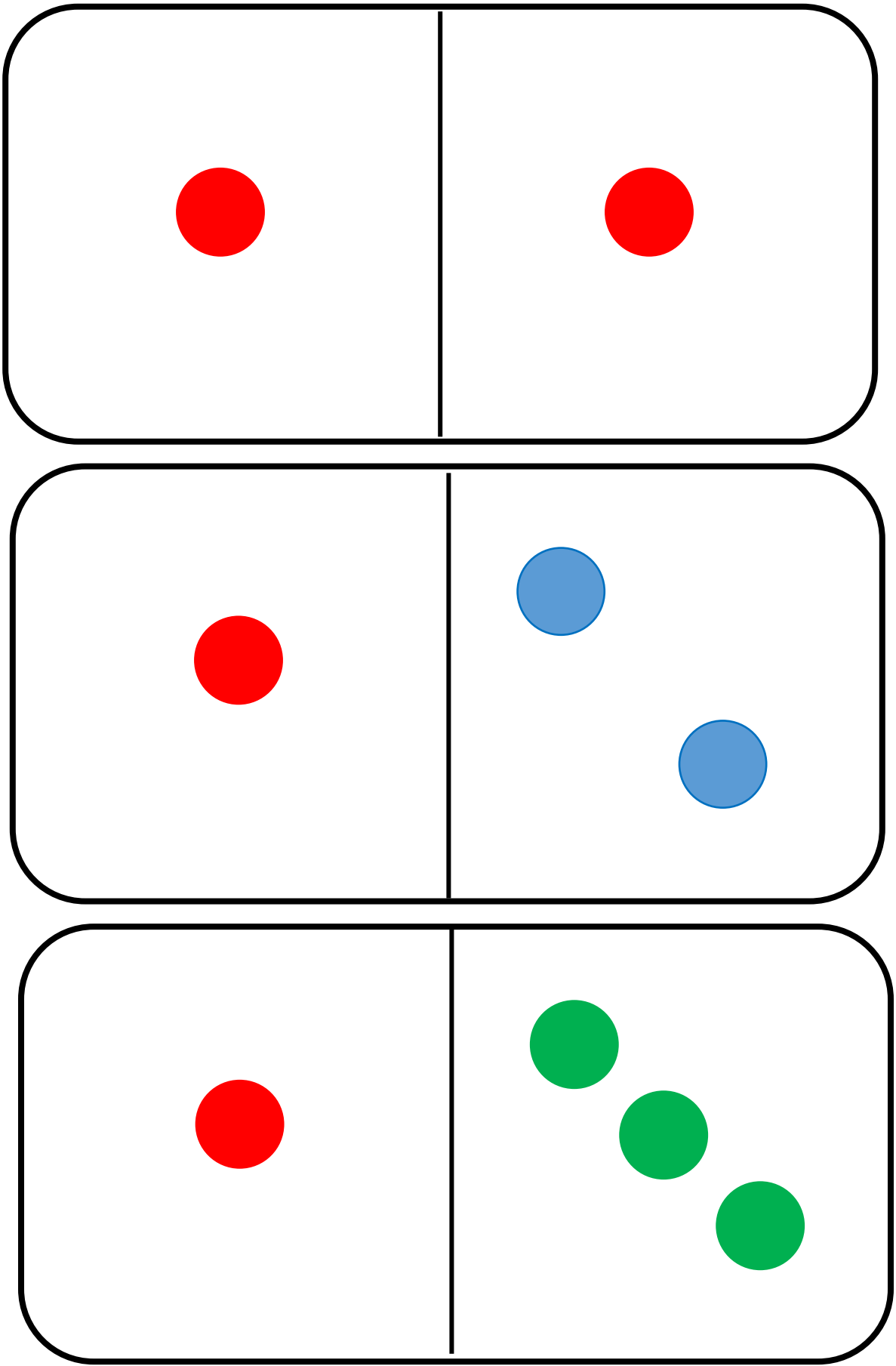

© 2020 Inspired Instruction, LLC. All Rights Reserved.

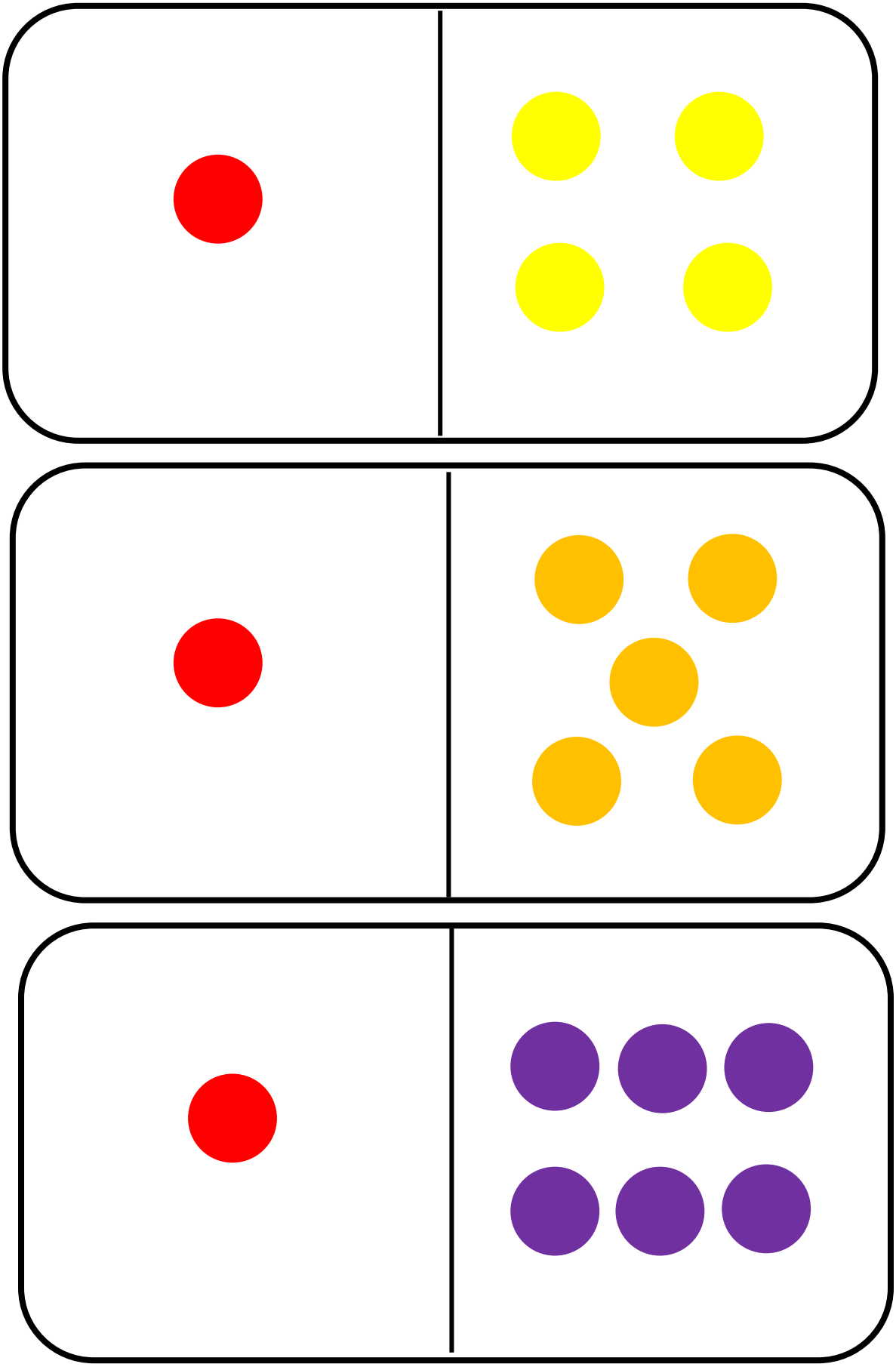

© 2020 Inspired Instruction, LLC. All Rights Reserved.

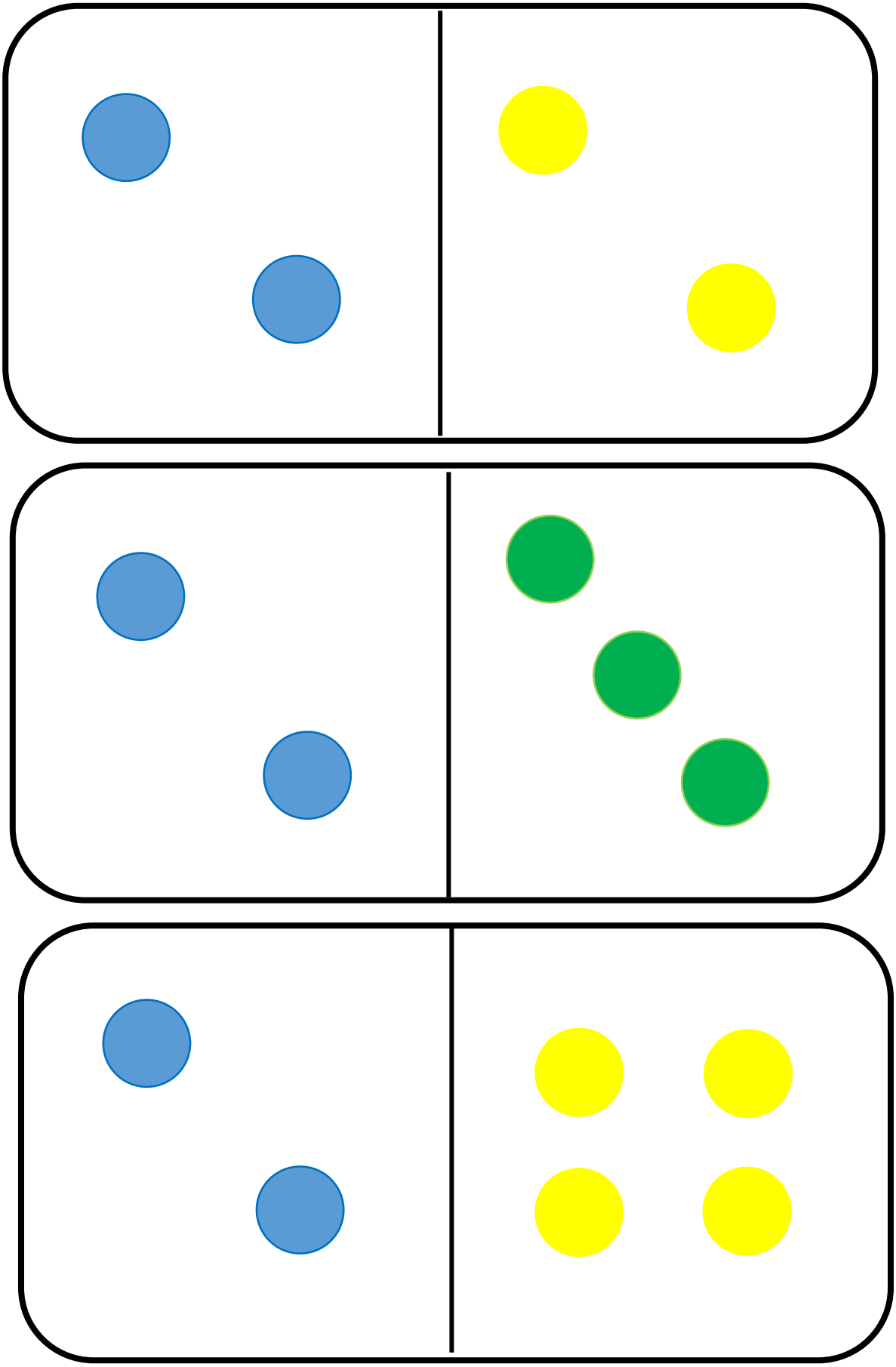

© 2020 Inspired Instruction, LLC. All Rights Reserved.

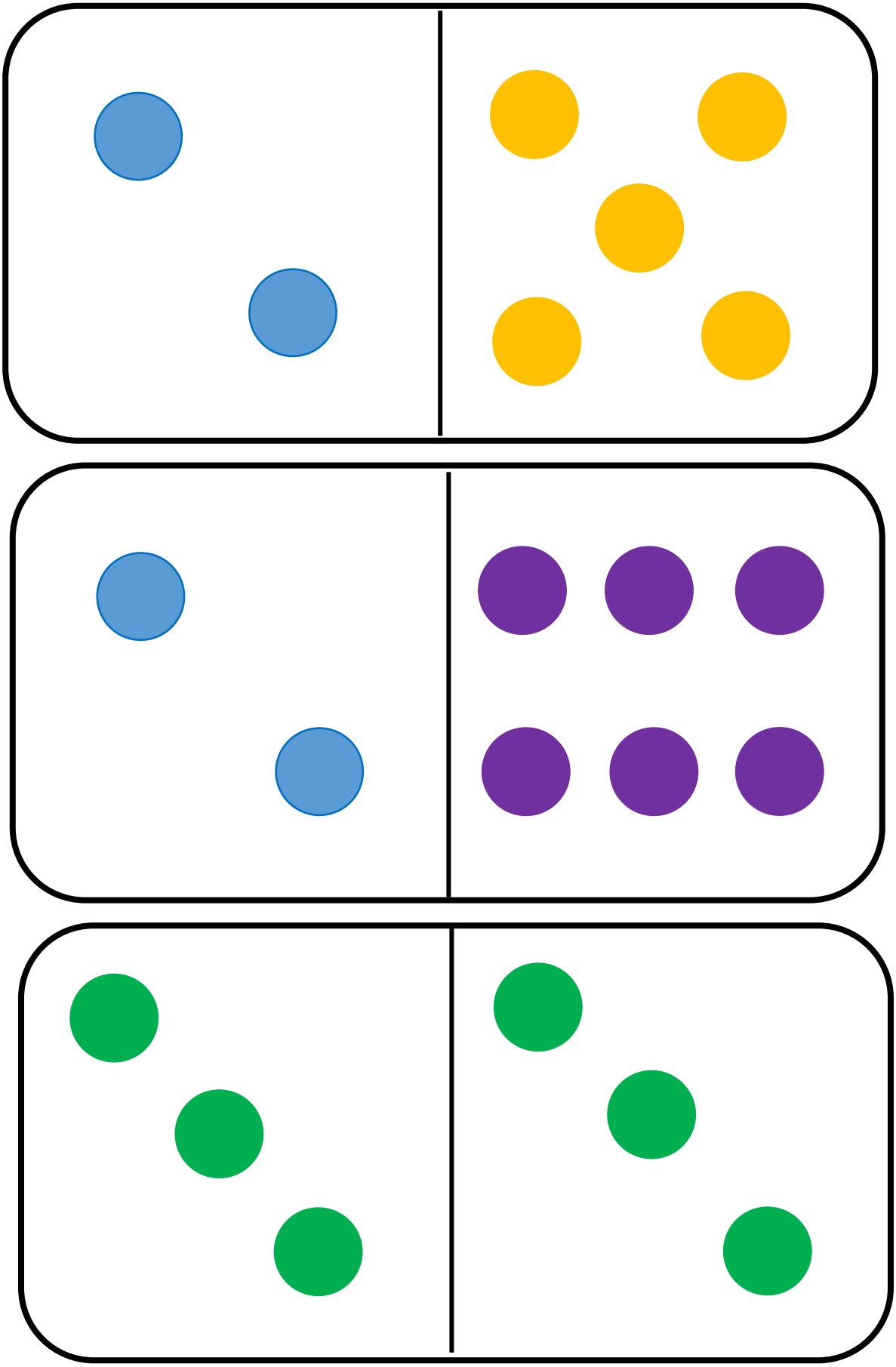

© 2020 Inspired Instruction, LLC. All Rights Reserved.

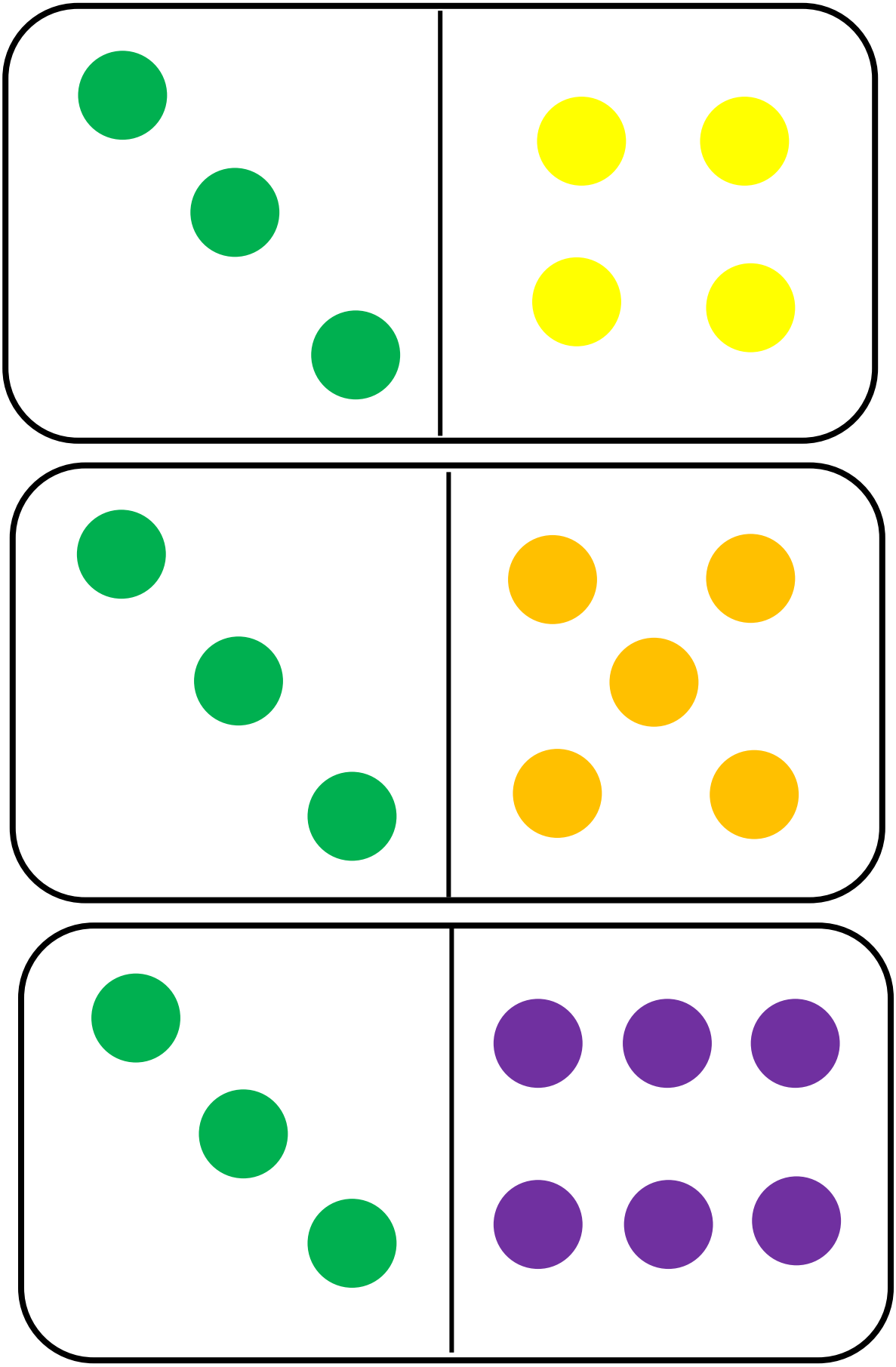

© 2020 Inspired Instruction, LLC. All Rights Reserved.

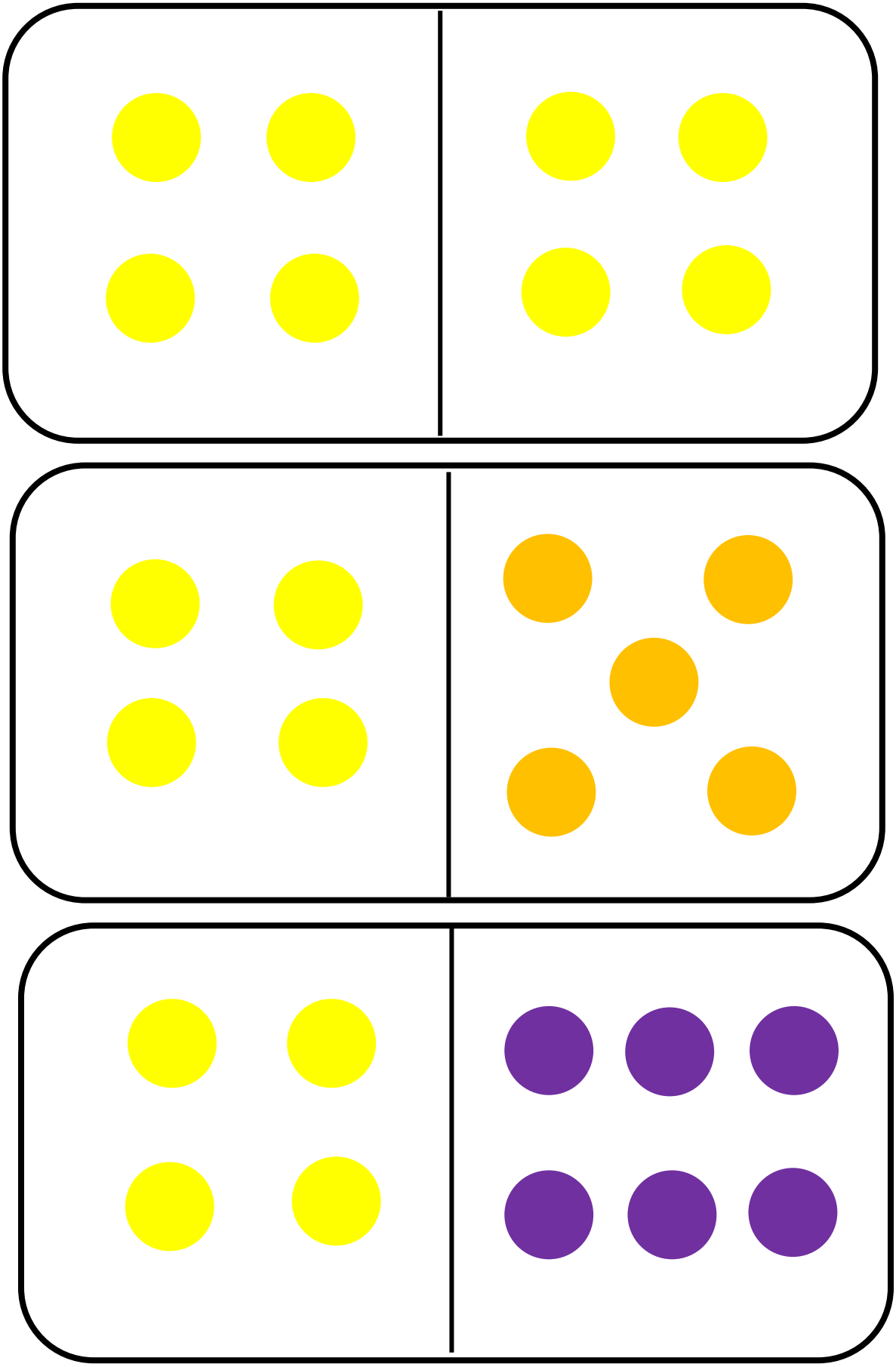

© 2020 Inspired Instruction, LLC. All Rights Reserved.

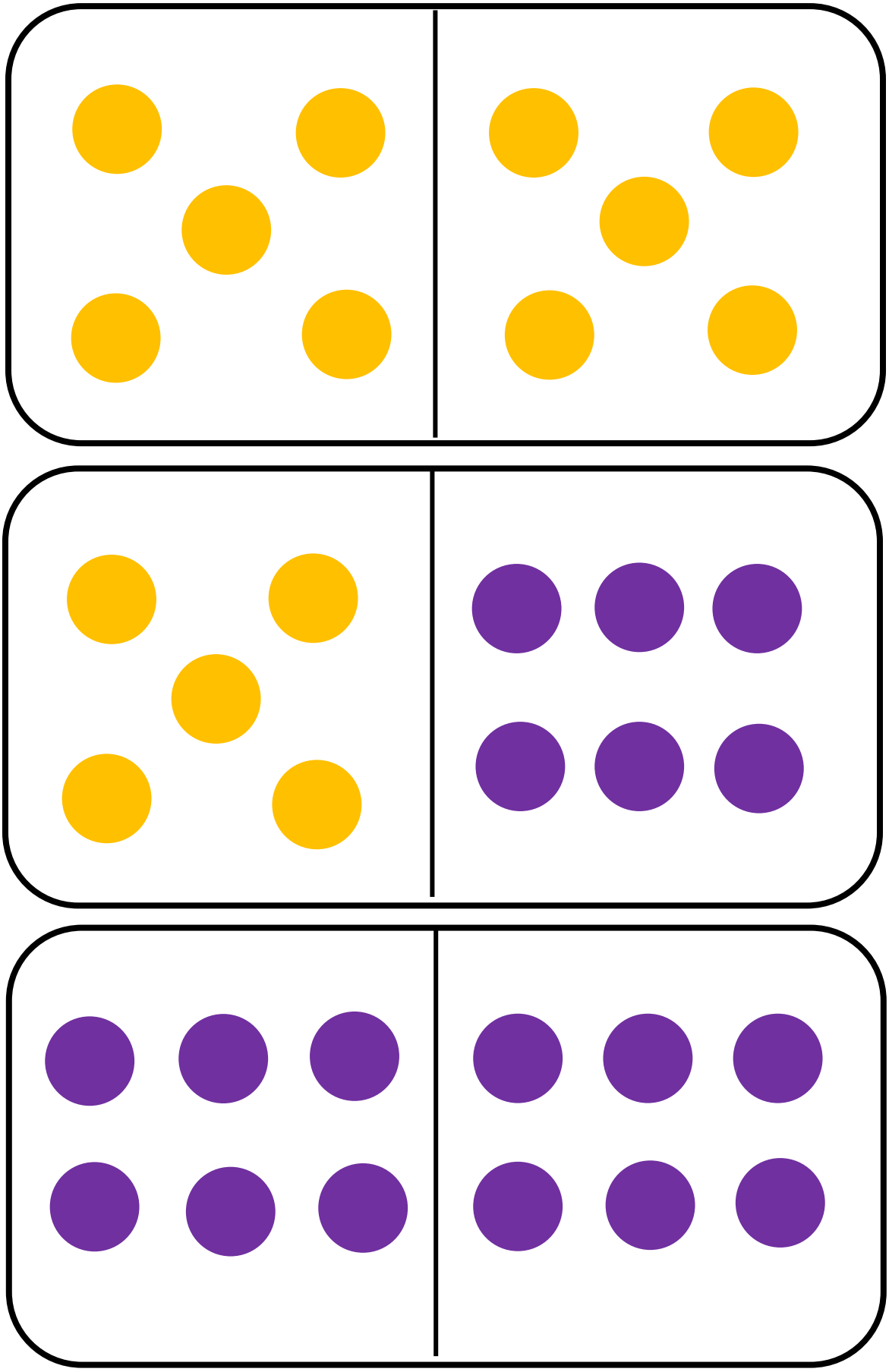

© 2020 Inspired Instruction, LLC. All Rights Reserved.

Name _____ Date _____

Domino Activity Sheet

Choose 6 dominoes. Draw a picture of each domino. Add the two sides together. Write the number sentence and solve.

1.

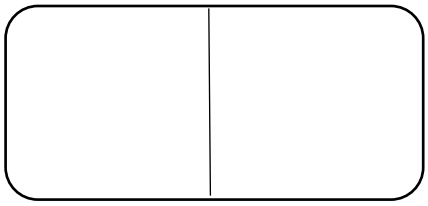

_____

2.

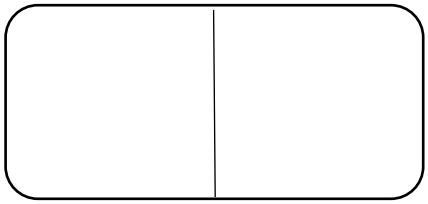

_____

3.

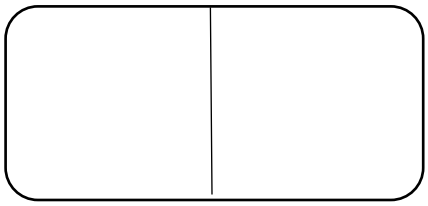

_____

4.

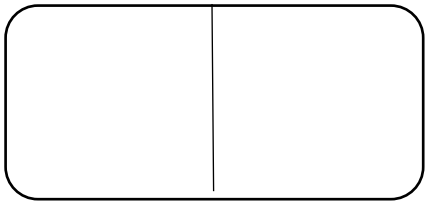

_____

5.

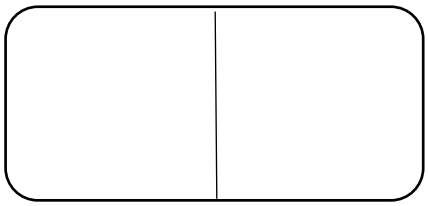

_____

6.

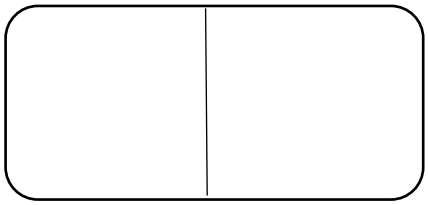

_____

© 2020 Inspired Instruction, LLC. All Rights Reserved.

Name _____ Date _____

Domino Extension

Draw three dominoes that will add up to the number 6.

1. 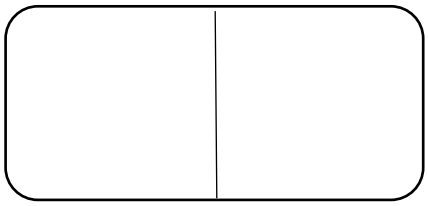

2. 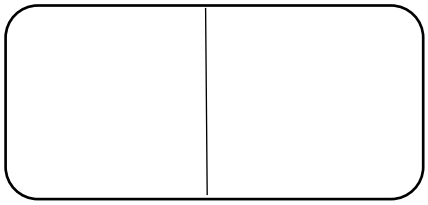

3. 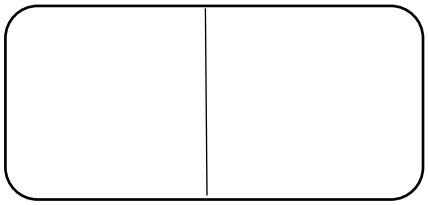

© 2020 Inspired Instruction, LLC. All Rights Reserved.